Greater Than or Less Than

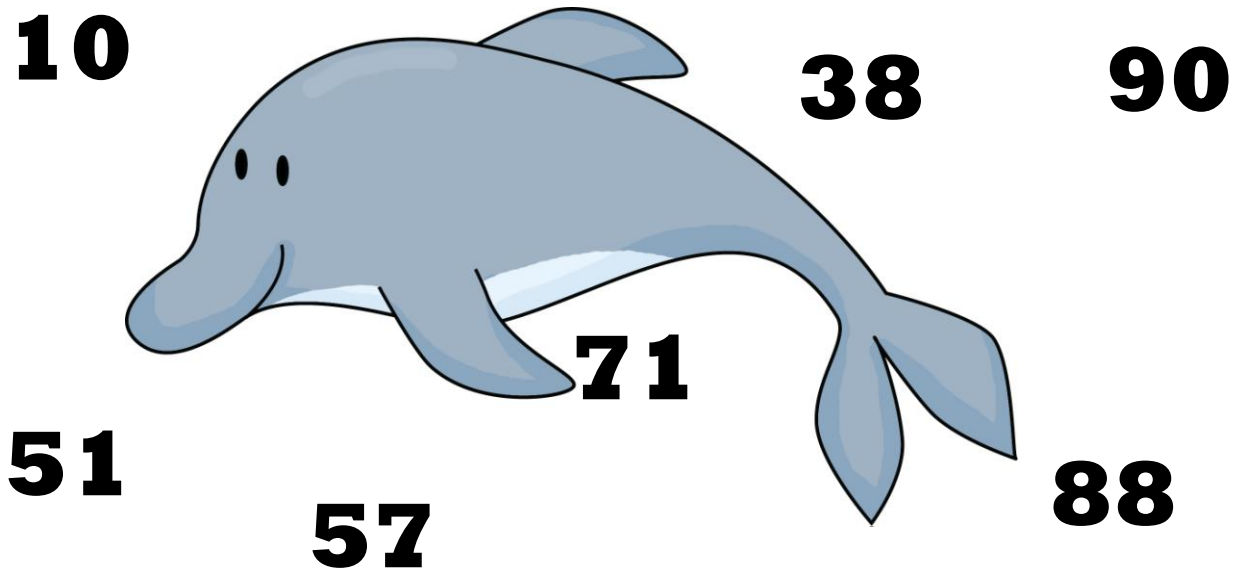

Directions

Use the activity cards to compare two two-digit numbers based on meanings of the tens and ones digits, Decide whether numbers are greater than or less than 50. Practice using with the symbols > or < on the activity worksheet.

Graphics @ Scrappin Doodles

Greater Than 50

Less Than 50

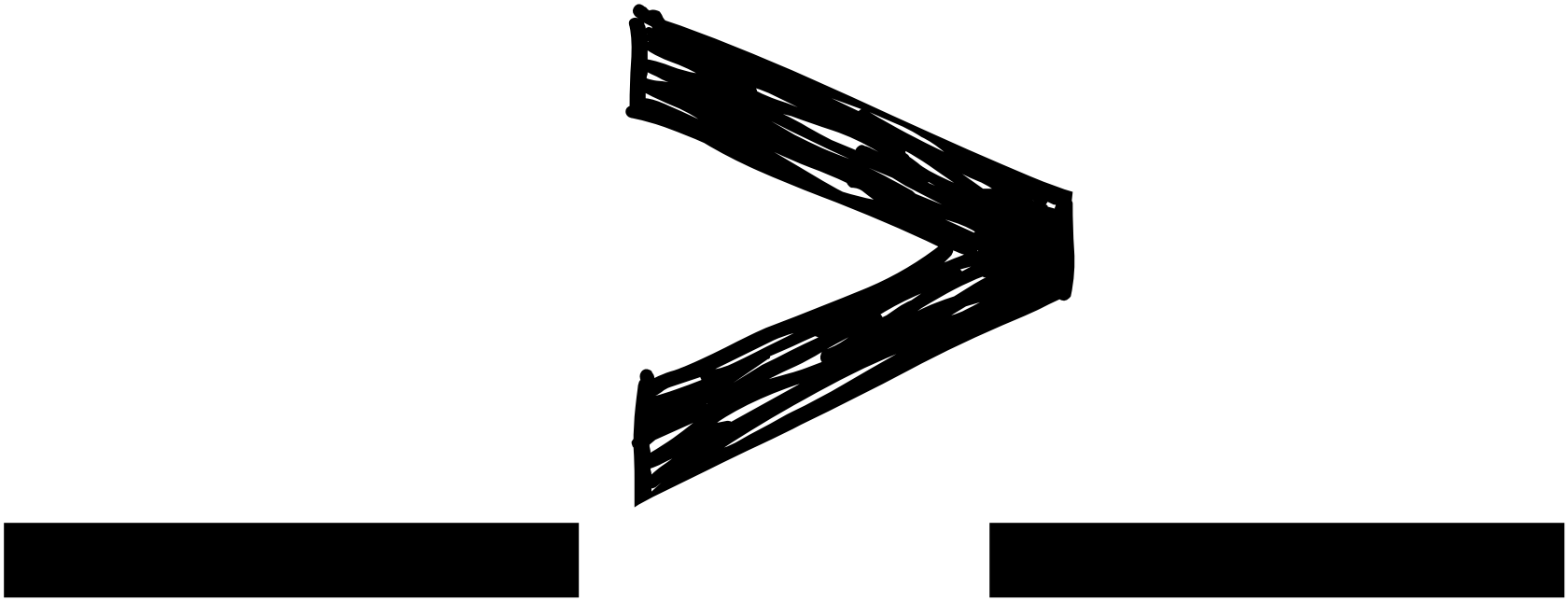

www.HaveFunTeaching.com

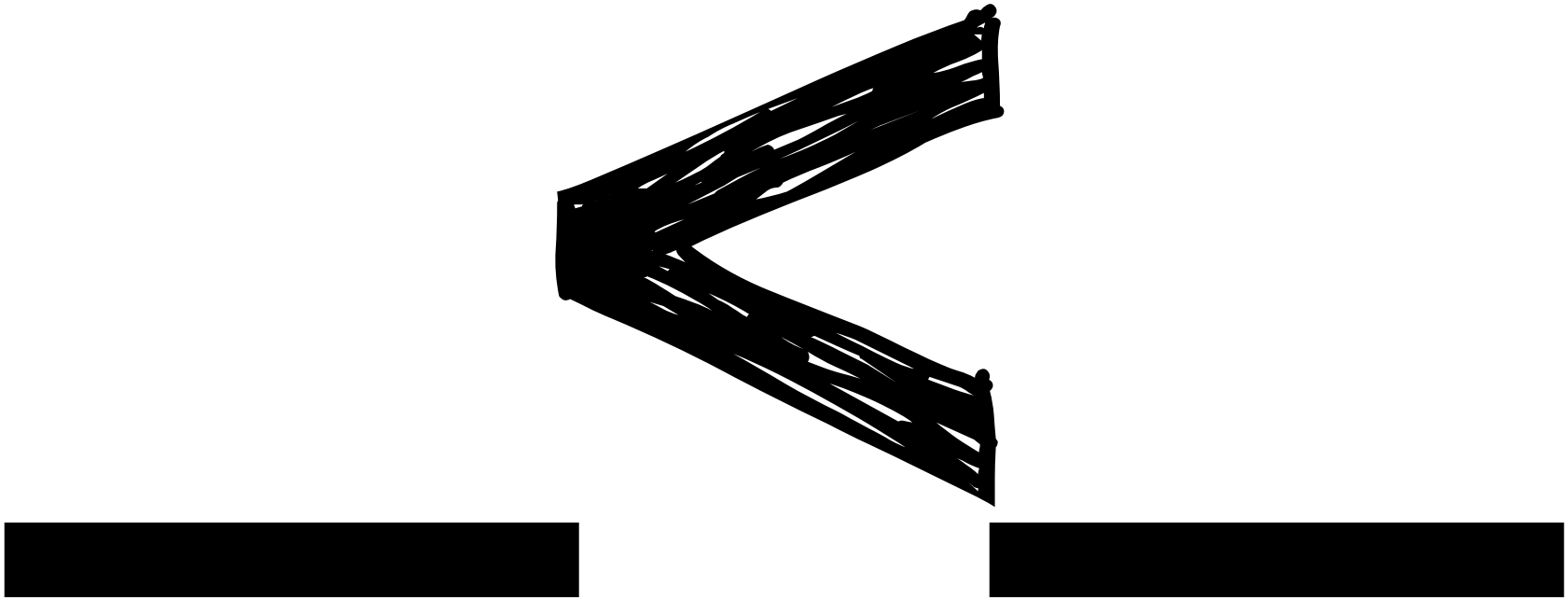

www.HaveFunTeaching.com

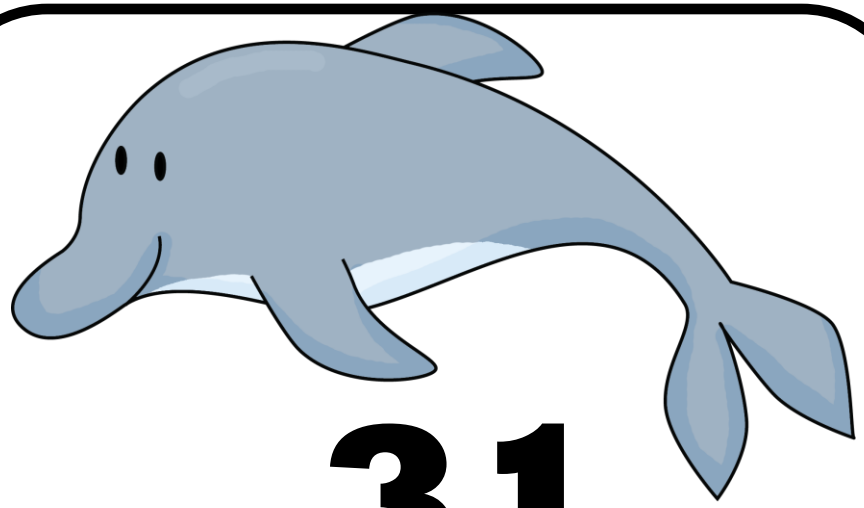

31

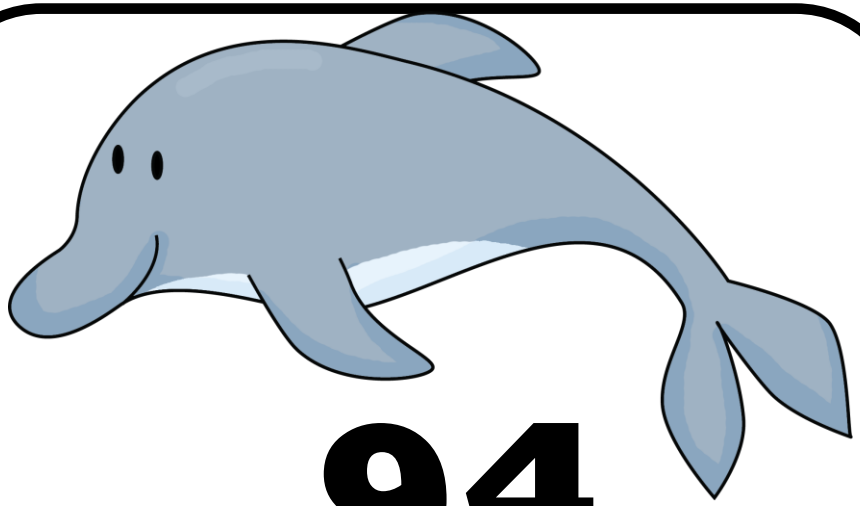

94

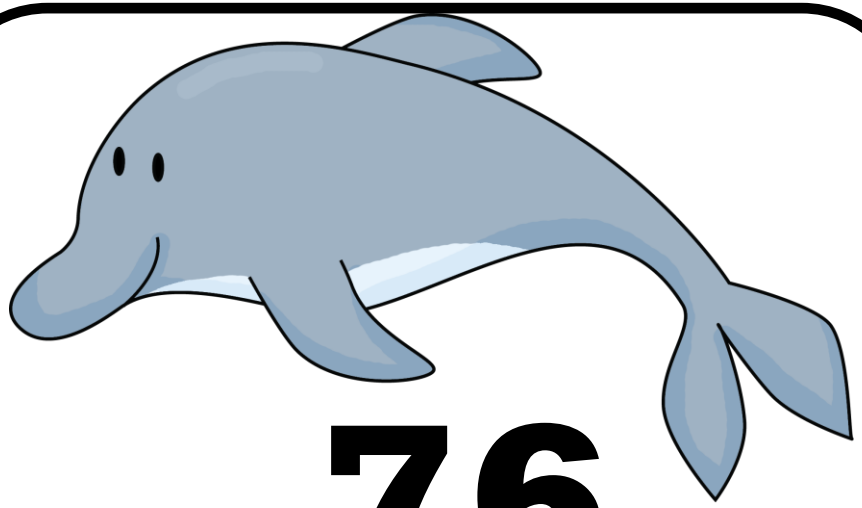

76

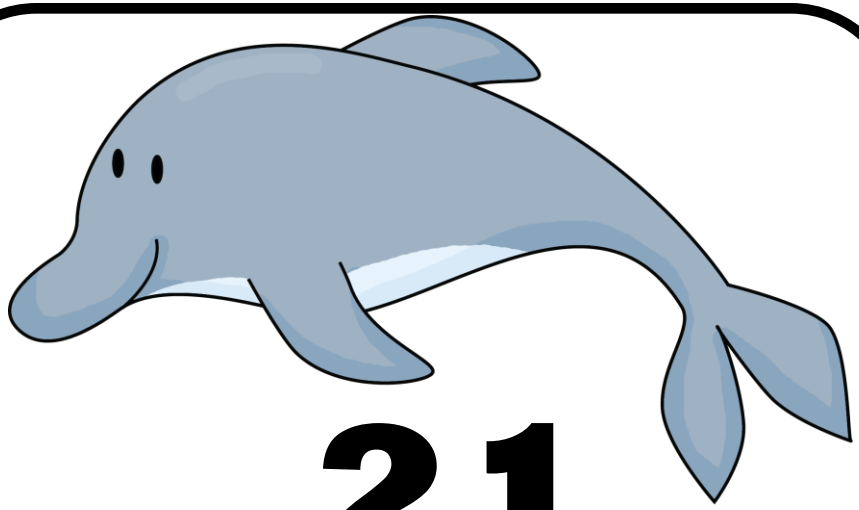

21

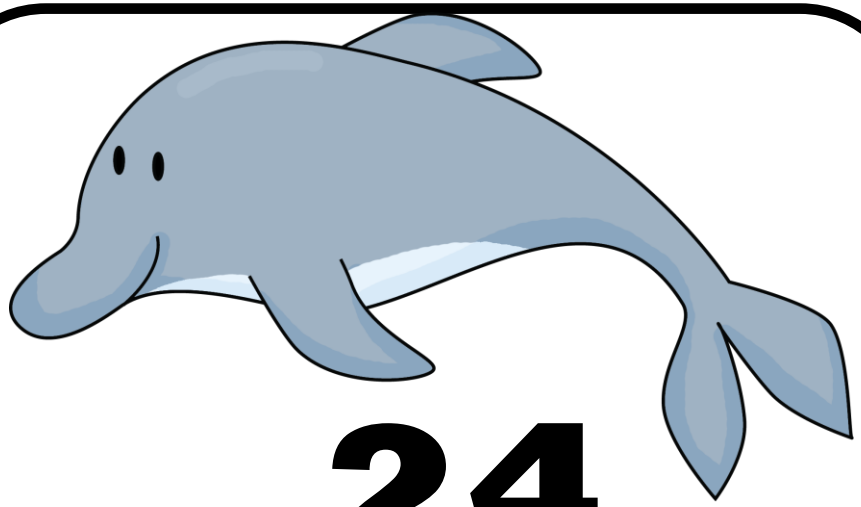

24

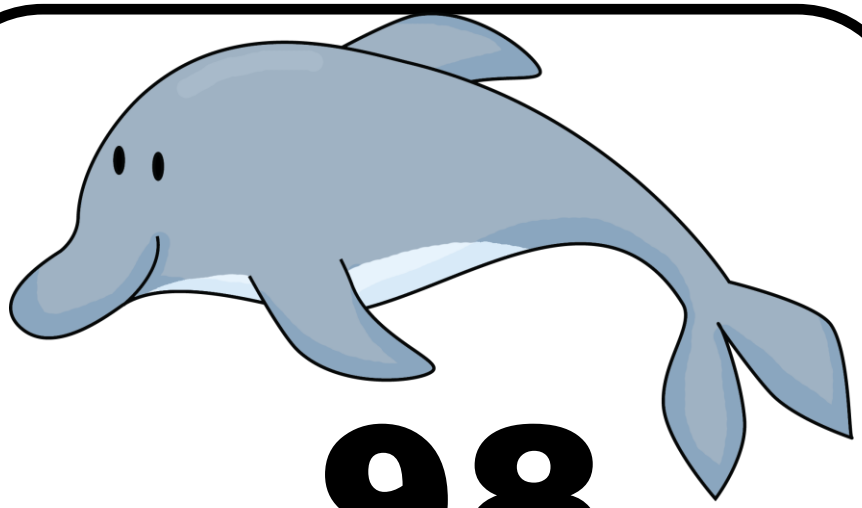

98

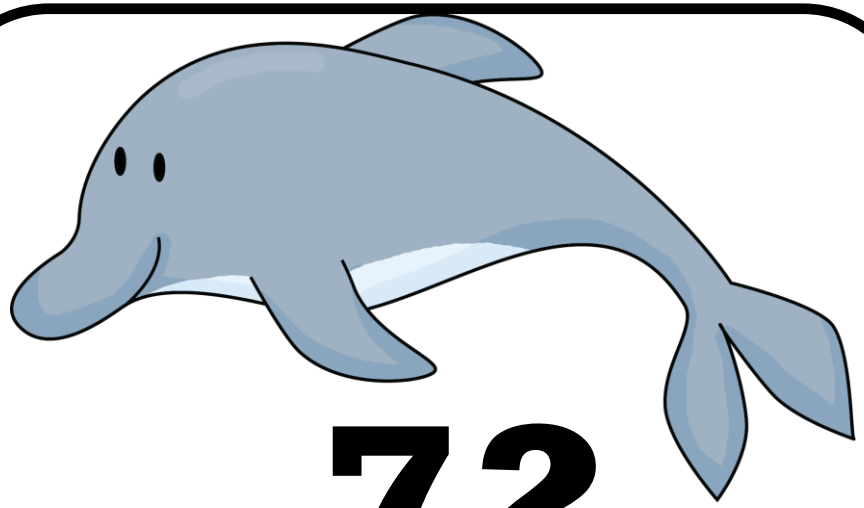

72

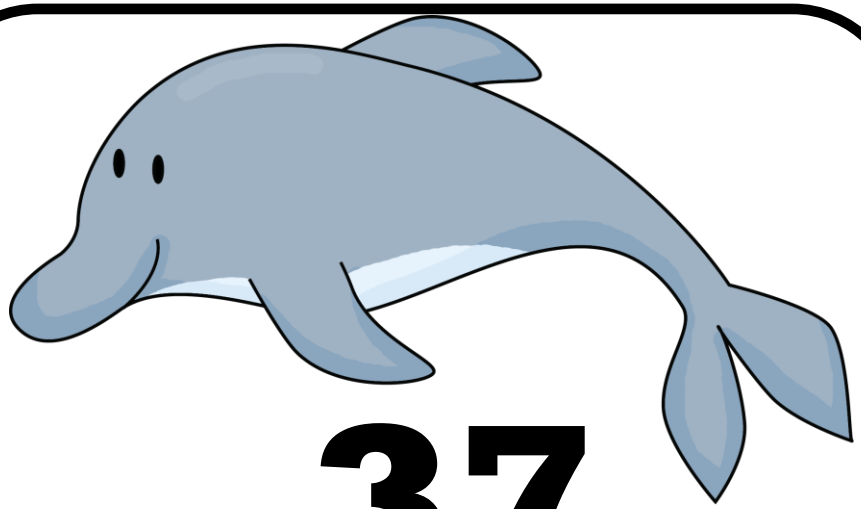

37

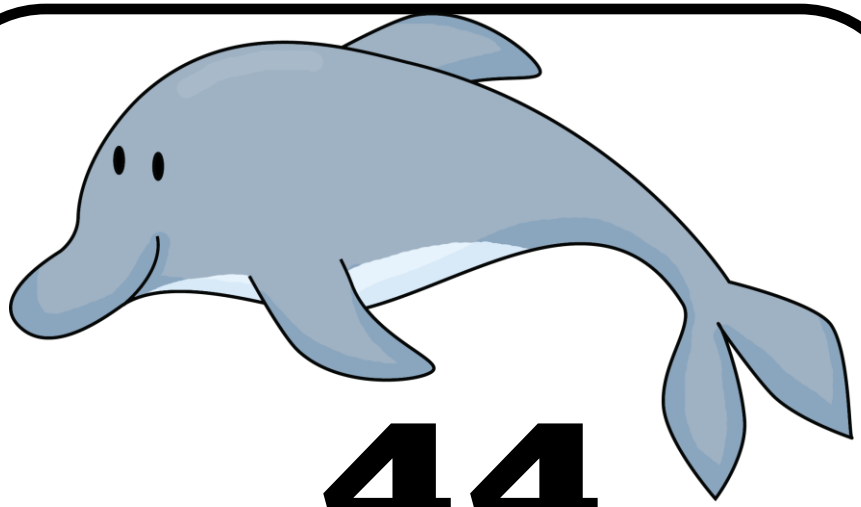

44

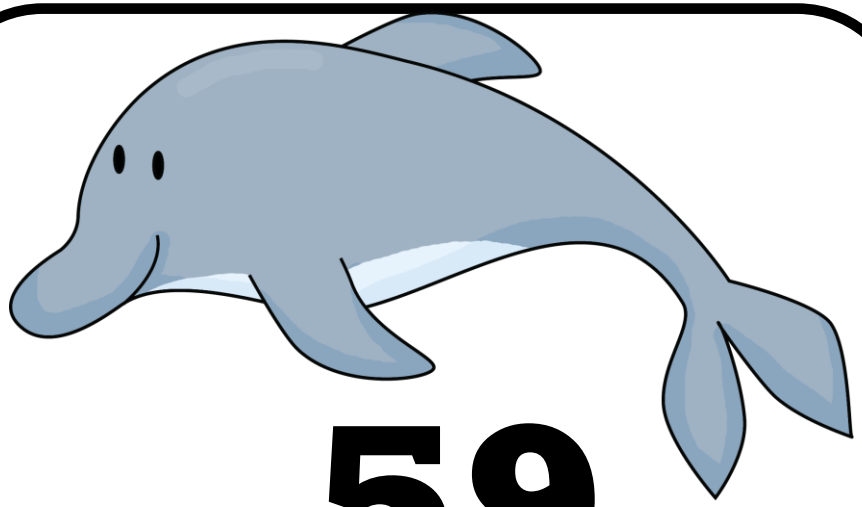

59

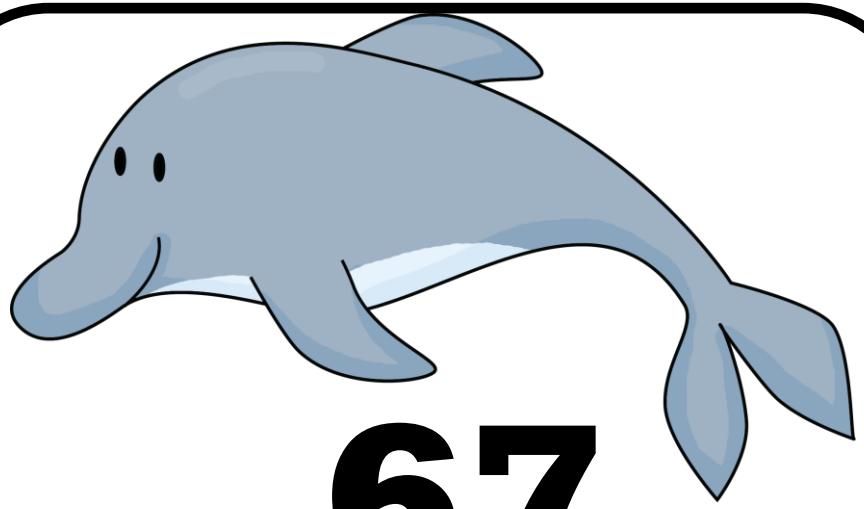

67

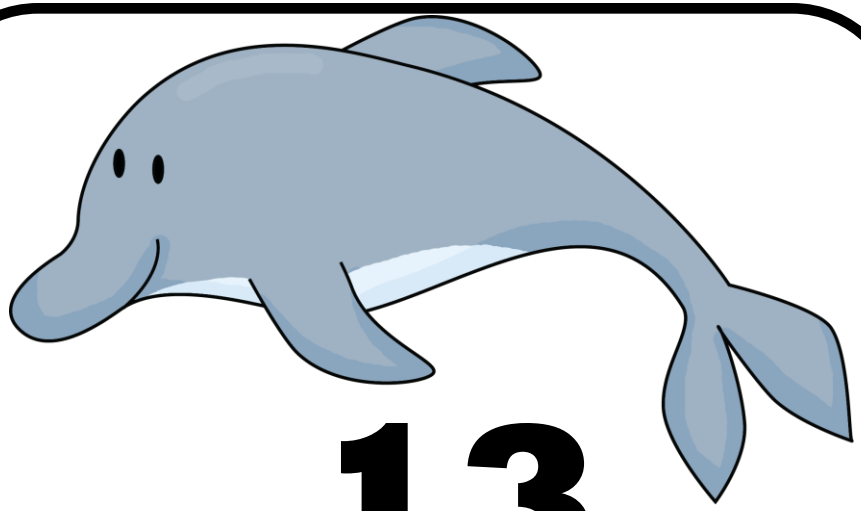

13

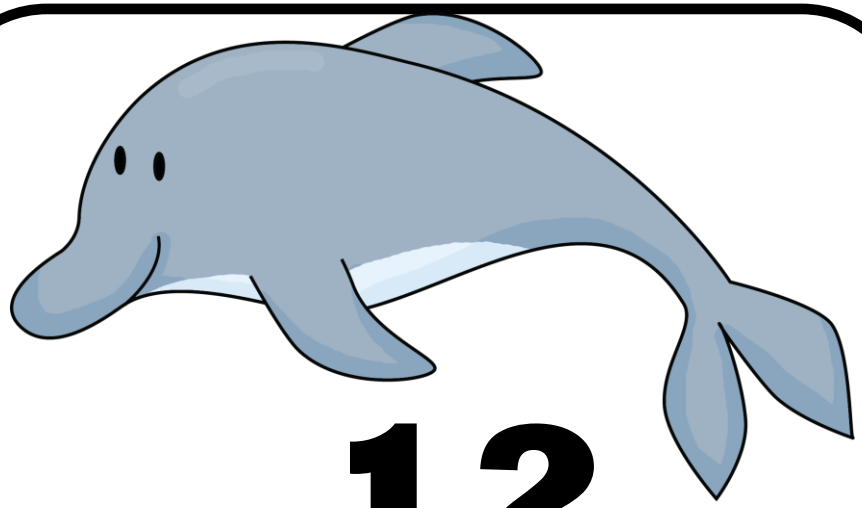

12

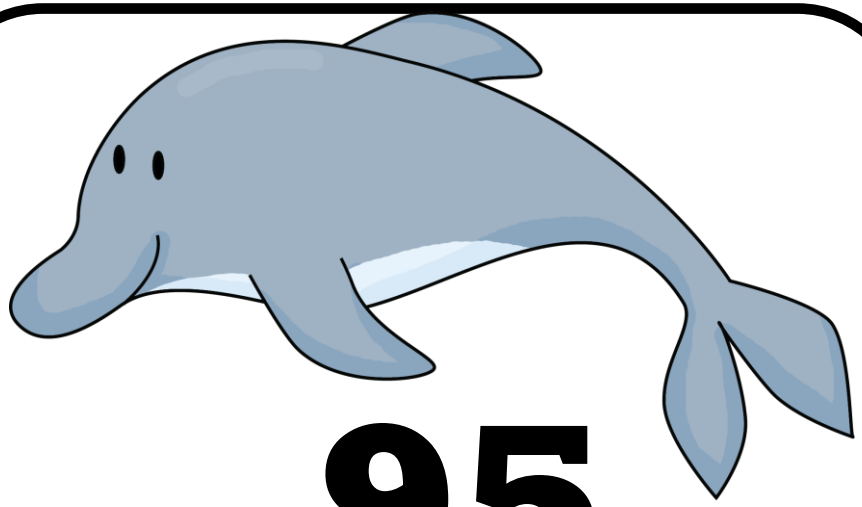

95

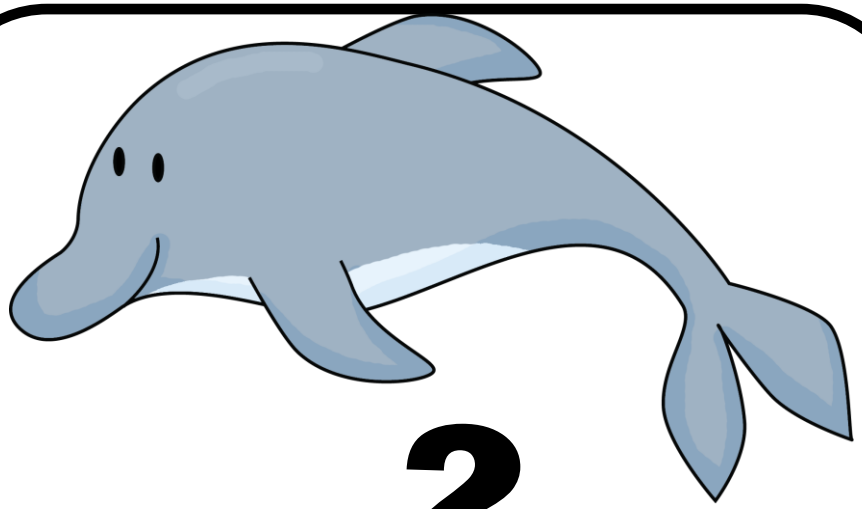

2

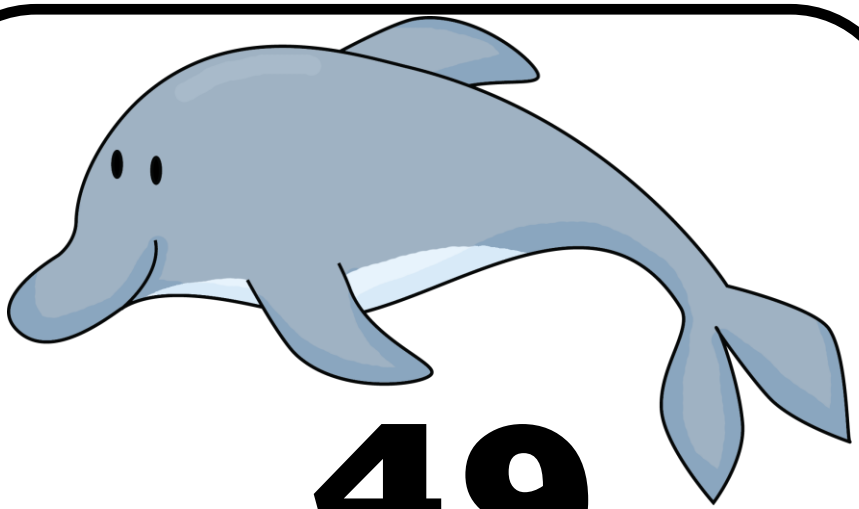

49

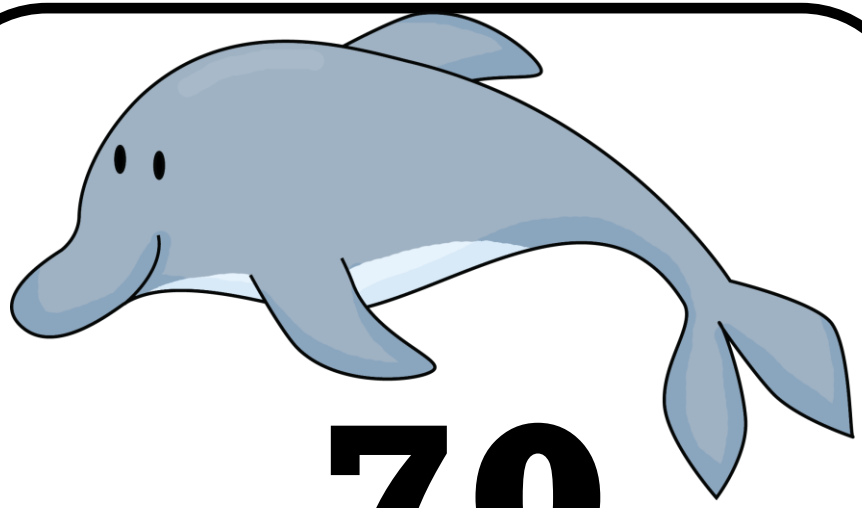

70

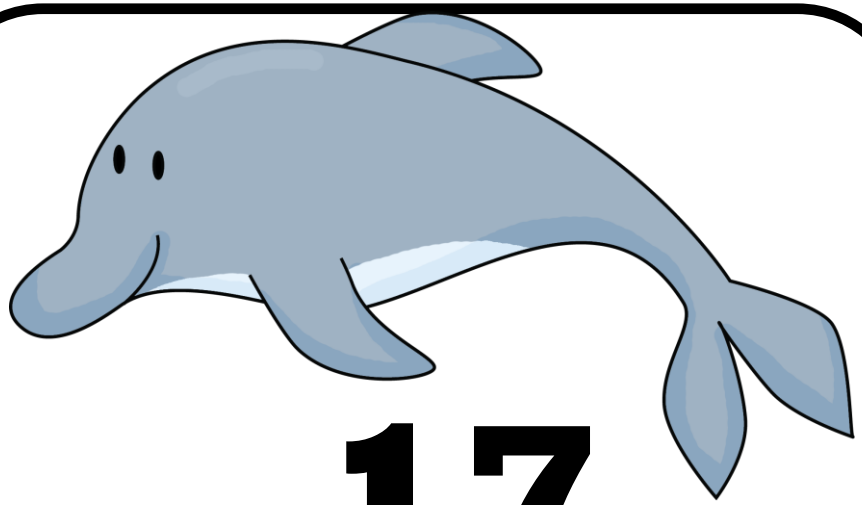

17

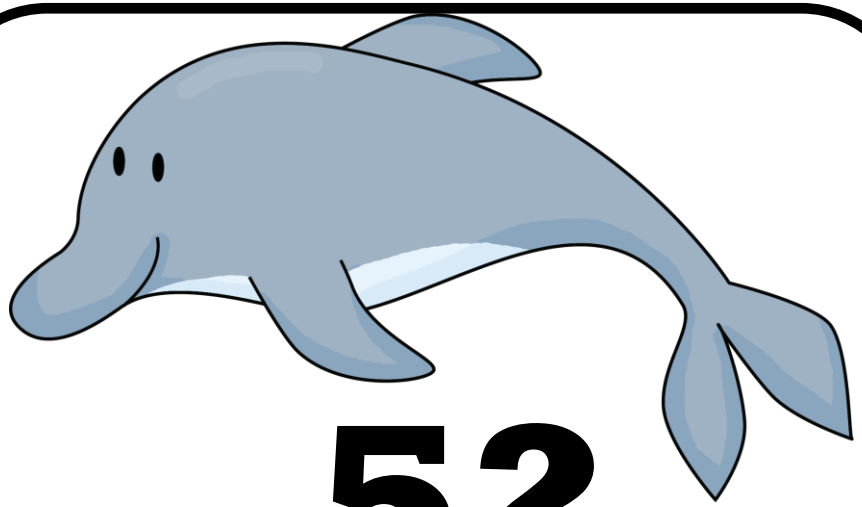

52

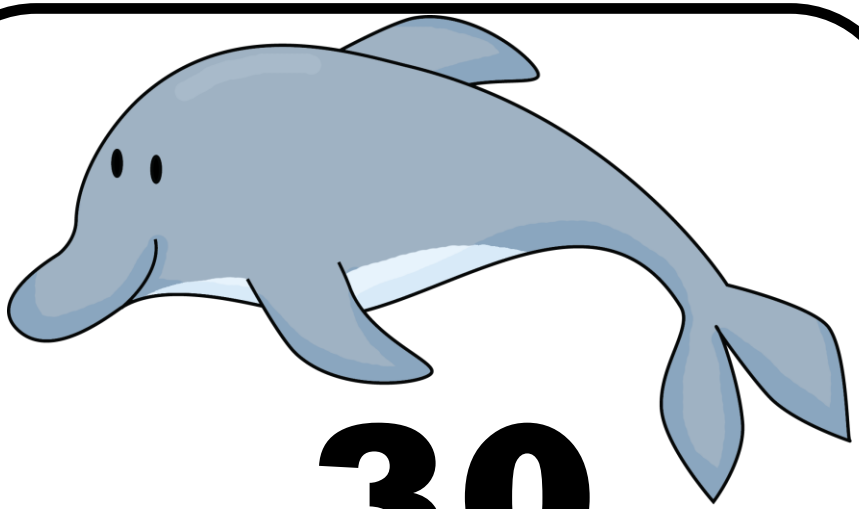

30

Name: _____

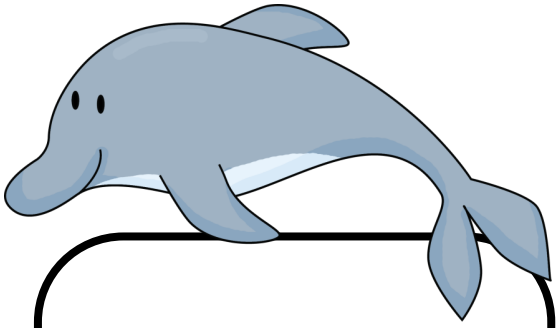

Use > or < to make the equation true.

36 ____ 89	19 ____ 49	13 ____ 23
17 ____ 90	10 ____ 70	89 ____ 29
89 ____ 27	39 ____ 19	43 ____ 37
56 ____ 33	20 ____ 19	46 ____ 67
23 ____ 11	15 ____ 51	23 ____ 98
67 ____ 56	67 ____ 76	14 ____ 66

www.HaveFunTeaching.com